Name: _____

F-2

1.

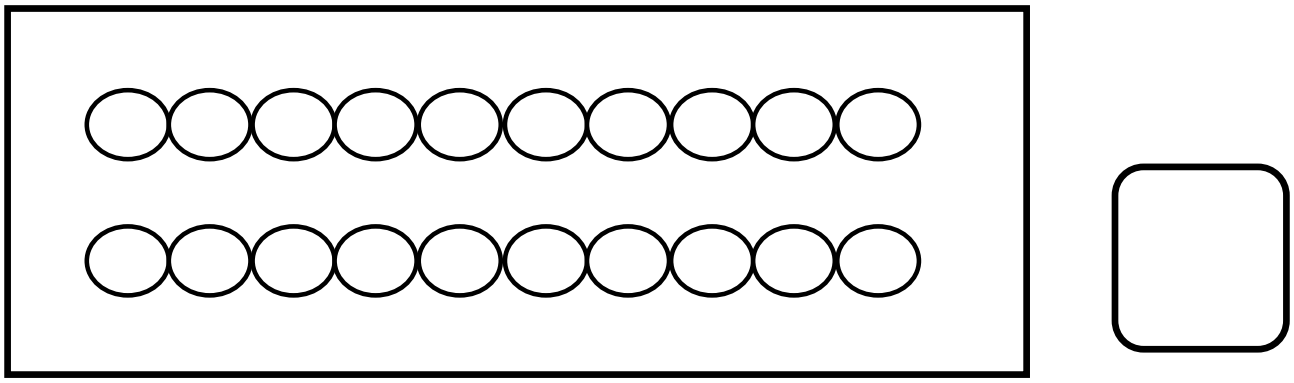

On the first chain, color the first 6 beads green. On the next chain, color fewer than 6 beads red. How many beads did you color red? Write the number in the box.

_____ red beads is fewer than 6.

2. Which has fewer? The 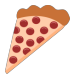 or 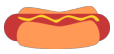 ?

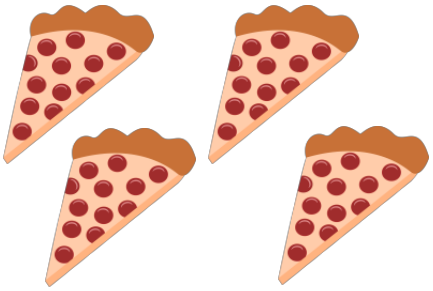

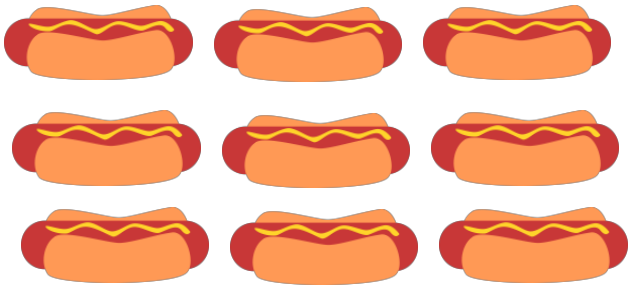

Circle the set that has fewer.

Which has more? The 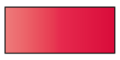 or 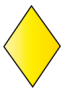 ?

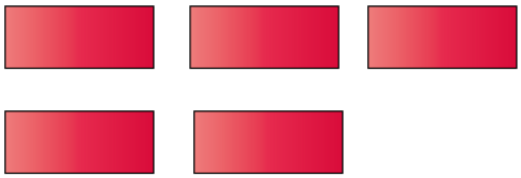

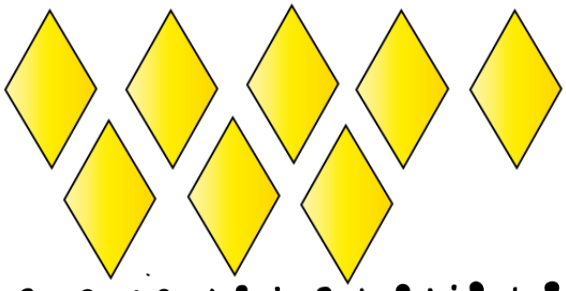

Circle the set that has more.

3.

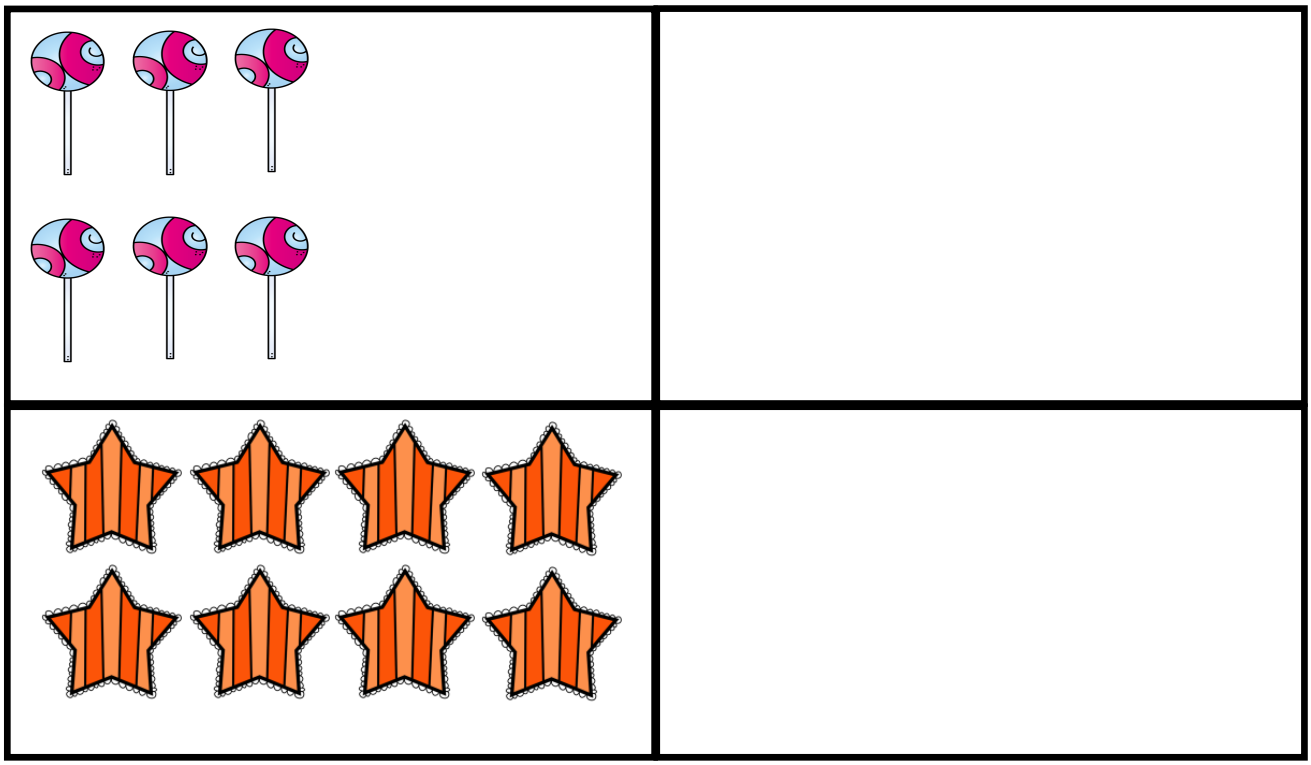

Count the objects in the first box. Draw the same number of circles in the empty box.

4.

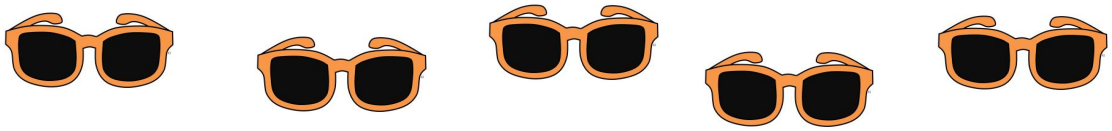

How many sunglasses? _____
Draw a sun for every pair of sunglasses.
Draw 1 more sun.
How many suns? _____

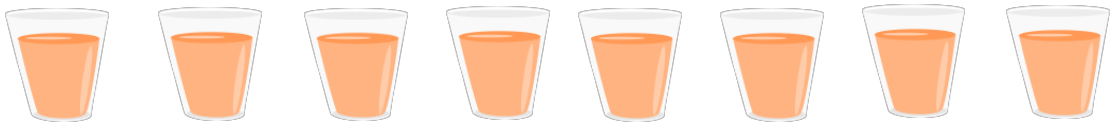

How many glasses? _____
Draw a straw for every glass.
Cross out 1 straw.
How many straws? _____

Topic F – Comparison of Sets within 10

I can relate more and less to length. Problem 1 - /4	I can compare sets informally using more or fewer. Problem 2 - /2
I can identify and create a set that has the same number of objects. Problem 3 - /2	I can reason to identify how many to match and make a set that has 1 more/1 less. Problem 4 - /8

Score:

/16

Name: _____